GOVERNMENT MODEL HIGHER PRIMARY SCHOOL, TAYLUR,
MULBAGAL TALUK

FIRST SUMMATIVE ASSESSMENT (SA 1) 2023 -24

ENVIRONMENTAL SCIENCE

Class: **1st Standard** **Student Name: _____**

Timings: **90 Minutes** Marks: **20**

I. Look at the picture and name the members of the Family **4 x 1= 4**

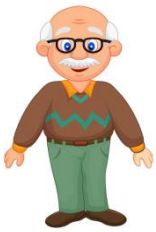

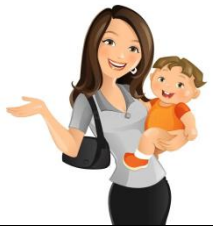

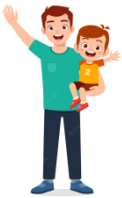

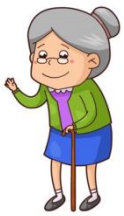

II.

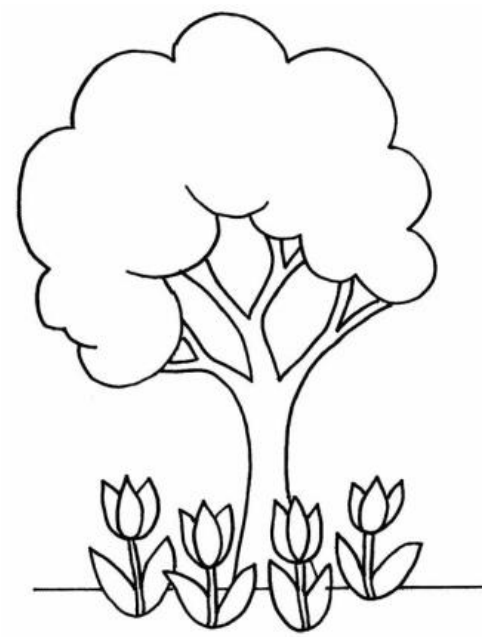

Colour the Plant **4 Marks**

III. Look at the picture and name the animals **4 x 1= 4**

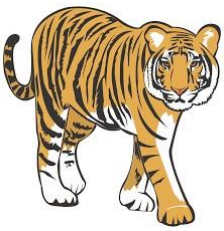

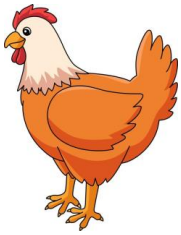

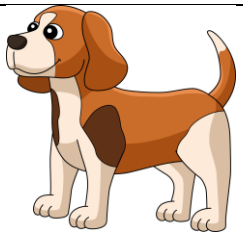

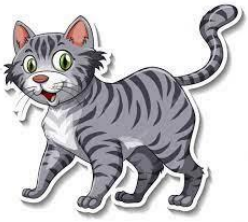

IV.

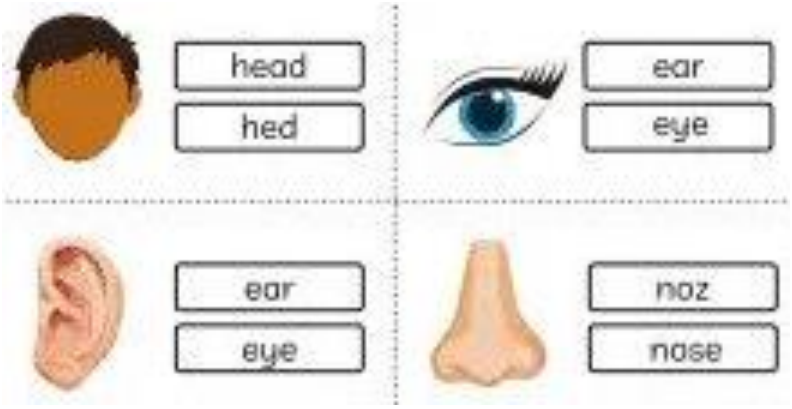

Circle the correct Parts of the Body **4 x 1= 4**

V. Name the Food Items **4 x 1= 4**

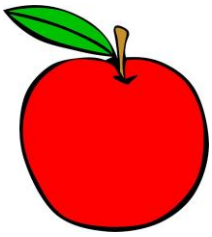

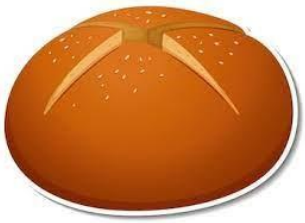

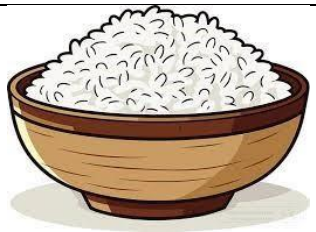

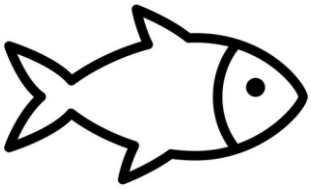

GOVERNMENT MODEL HIGHER PRIMARY SCHOOL, TAYLUR,
MULBAGAL TALUK

FIRST SUMMATIVE ASSESSMENT (SA 1) 2023 -24

BILINGUAL ENGLISH

Class: **1st Standard** **Student Name: _____**

Timings: **90 Minutes** Marks: **20**

I. Write the Capital and Small Alphabets 5 x 2= 10

CAPITAL ALPHABET

A				**E**					
	L					**Q**			
		W			**Z**				

SMALL ALPHABET

a			**d**					**j**	
		m					**r**		
u					**Z**				

II. Write the ending sounds 4 x 1= 4

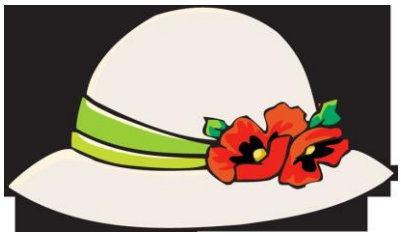

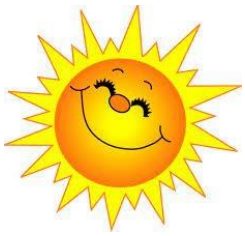

Ha_____	**Su_____**

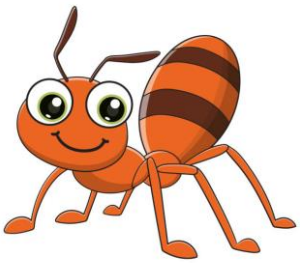

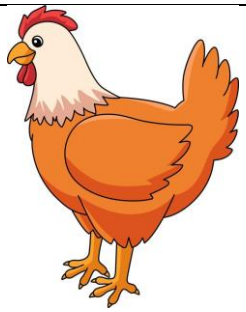

An_____	**He_____**

III. Build some words yourself, (One is done for you) **3 x 1= 3**

s	+	a	+	t	=	sat
l	+	e	+	t	=	
m	+	a	+	y	=	
j	+	u	+	g	=	

IV.

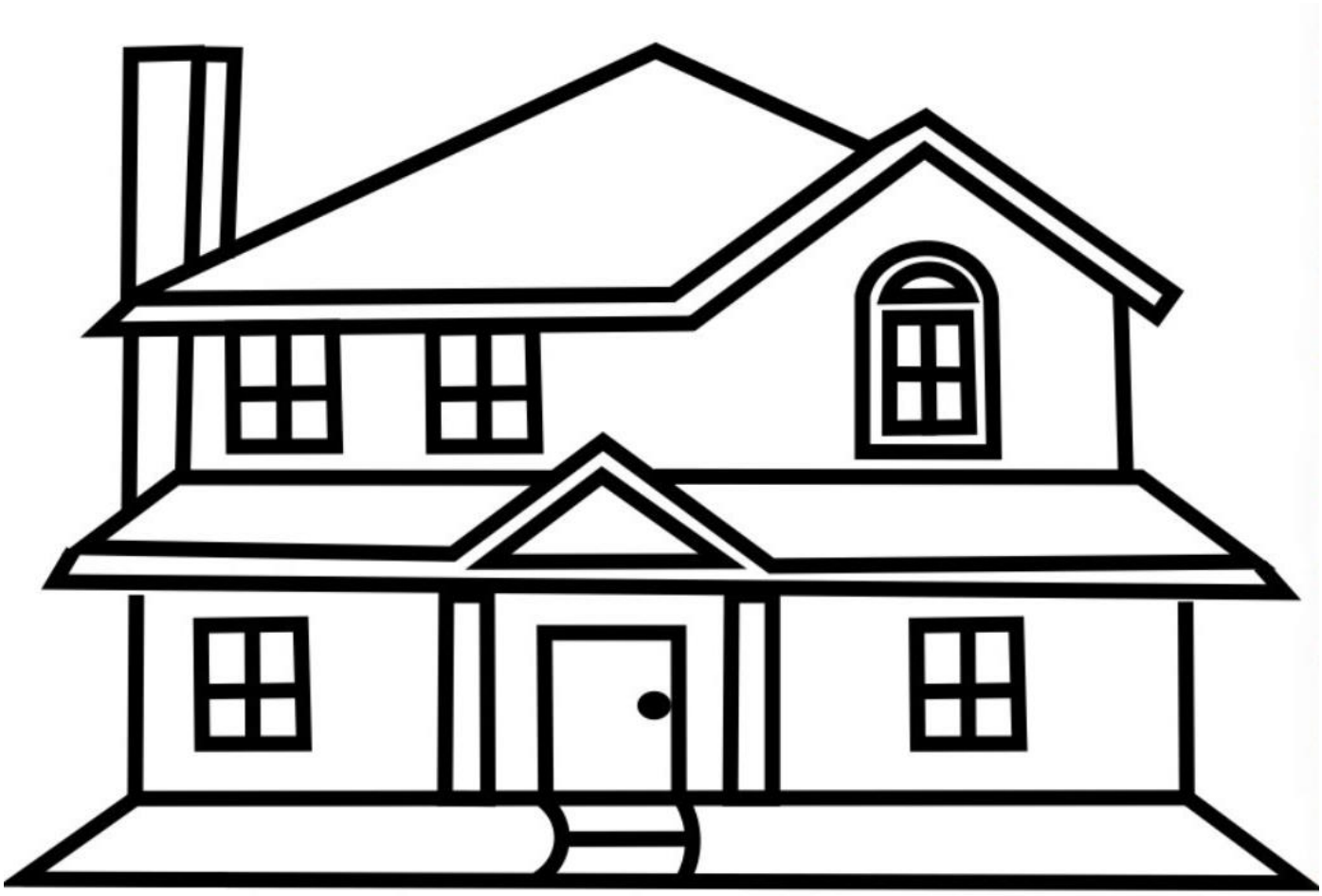

Colour the Picture **3 x 1= 3**

GOVERNMENT MODEL HIGHER PRIMARY SCHOOL, TAYLUR,
MULBAGAL TALUK

FIRST SUMMATIVE ASSESSMENT (SA 1) 2023 -24

MATHEMATICS

Class: **1st Standard** **Student Name: _____**

Timings: **90 Minutes** Marks: **20**

I. Write the Numbers from 1 to 100 **10 Marks**

1	11	21	31	41	51	61	71	81	91
									100

II. Add the following **3 x 1= 3**

7	9	8
+2	+6	+1
_____	_____	_____
_____	_____	_____

III. Subtract the following **3 x 1= 3**

8	5	7
-2	-1	-4
_____	_____	_____
_____	_____	_____

IV. Count and Write **4 x 1= 4**

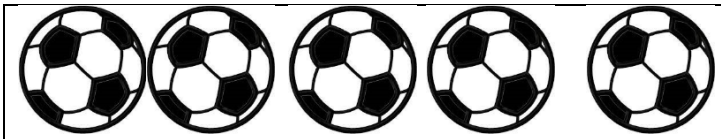	
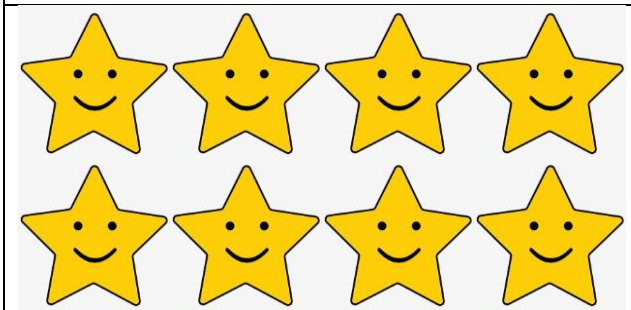	
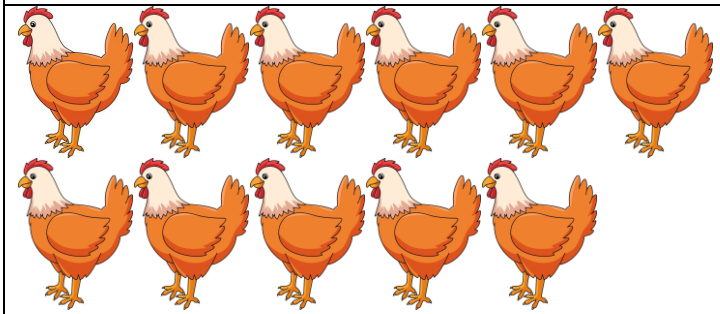	
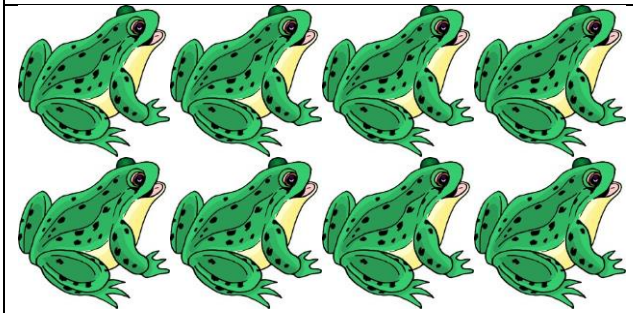	